Bingó

Gögn

Fjögur mismunandi spilaspjöld, þrír teningar, kubbar eða pappírsbútar og blað.

Lýsing á spilinu

- Spilið er fyrir fjóra þátttakendur
- Veljið spjöld úr sama flokki og merkið með A, B, C og D.
- Kastið upp þremur teningum og leggið saman punktana sem upp koma.
- Leggið kubb/pappírsbút yfir útkomuna á ykkar spjaldi þegar þið kastið (ef þið hafið hana).
- Það er bingó þegar þið hafið lagt ofan á allar tölurnar á ykkar spjaldi.
- Spilið minnst fjórum sinnum.
- Skiptið um spjald í hvert skipti.

Rannsakið

Í lok hvers spil skráið þið niður á blað hvaða spjald (A, B, C, D) varð nr. 1, 2, 3 og 4.

Svarið í lokin (eftir fjögur spil) eftirfarandi spurningum:

1. Hvaða summa kom oftast?
2. Hvaða summa er líklegust?
3. Hvaða bingóspjald finnst ykkur vera best?
4. Af hverju haldið þið að það sé þannig?
5. Eru bingóspjöldin sanngjörn?
6. Hannið a) **besta** og b) **versta** mögulega bingóspjald út frá lýsingunni á spilinu og rökstyðjið hvers vegna svo er.

8	5	18	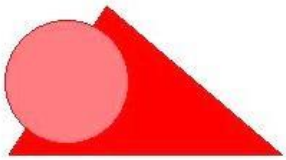
7	15	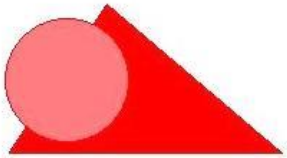	13
4	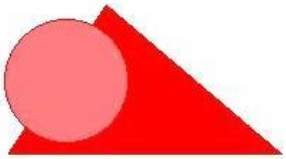	17	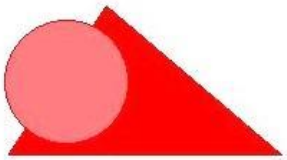

9	10	16	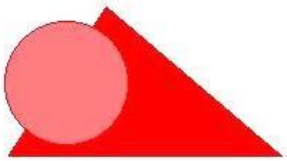
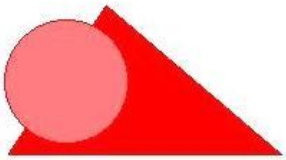	11	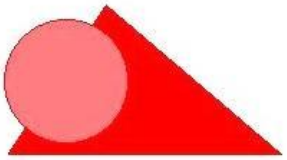	8
7	14	12	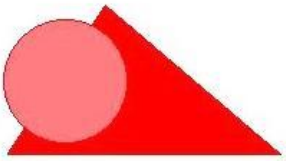

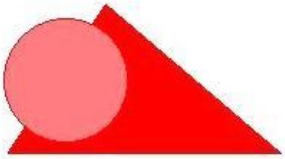	3	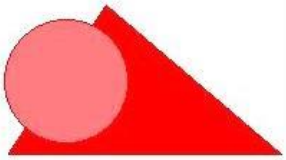	12
7	13	15	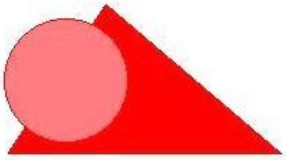
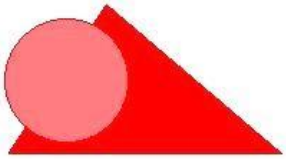	9	17	18

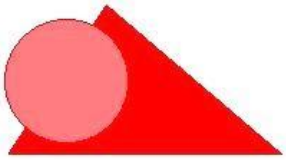	5	13	9
6	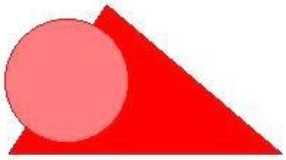	16	17
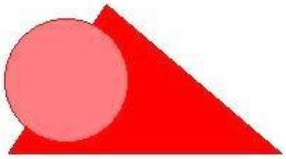	8	11	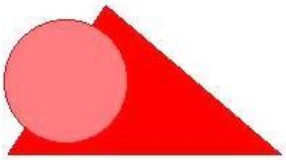

8	5	18	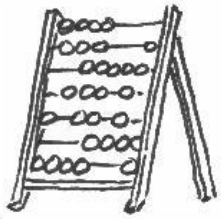
7	15	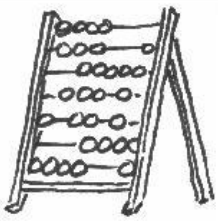	13
4	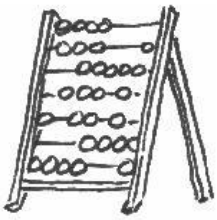	17	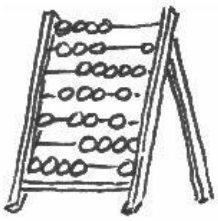

9	10	16	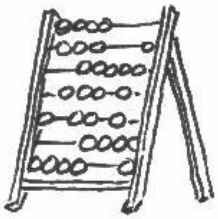
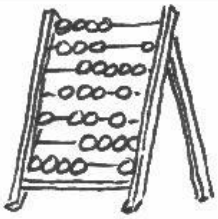	11	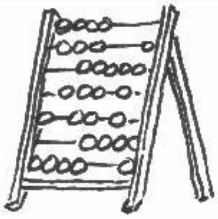	8
7	14	12	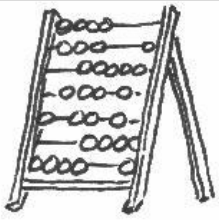

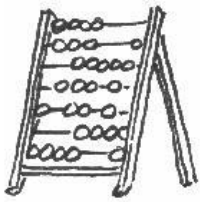	3	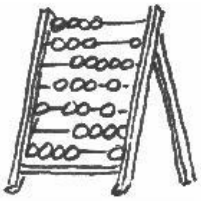	12
7	13	15	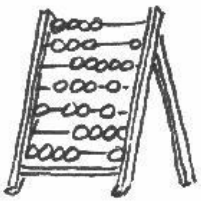
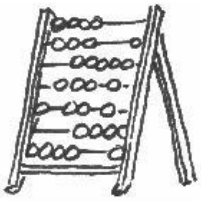	9	17	18

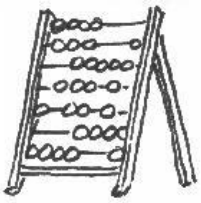	5	13	9
6	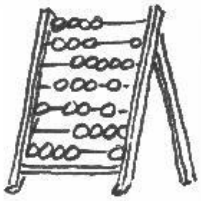	16	17
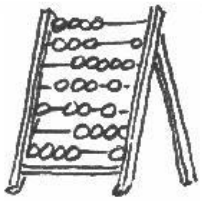	8	11	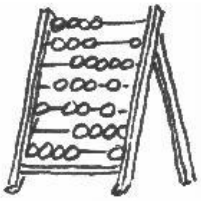

8	5	18	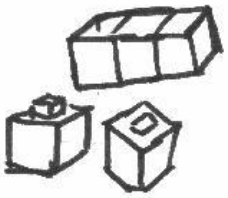
7	15	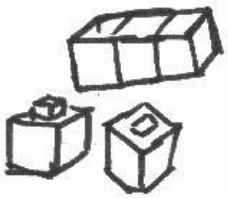	13
4	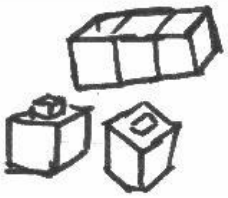	17	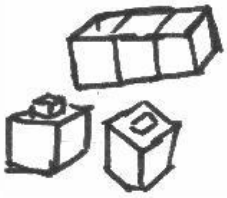

9	10	16	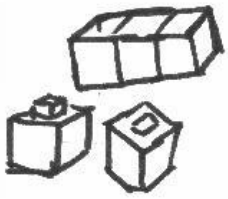
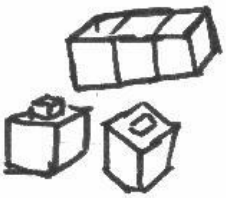	11	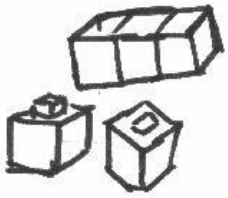	8
7	14	12	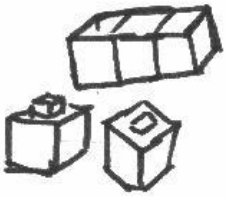

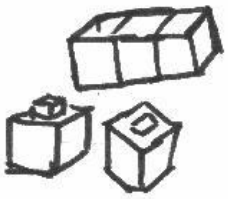	3	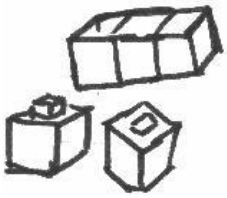	12
7	13	15	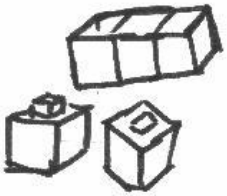
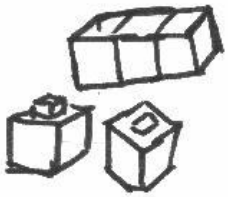	9	17	18

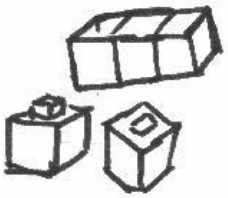	5	13	9
6	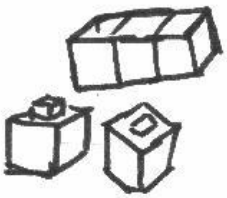	16	17
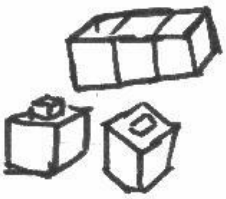	8	11	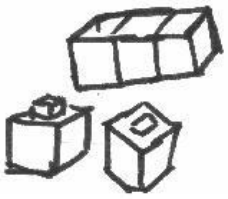

8	5	18	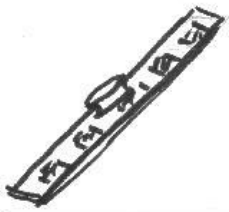
7	15	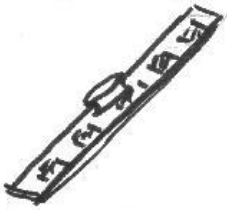	13
4	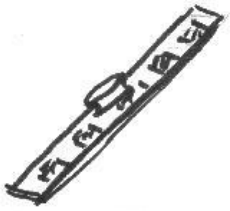	17	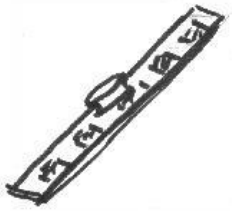

9	10	16	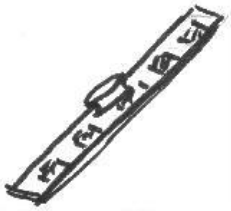
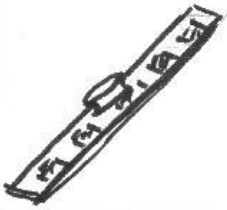	11	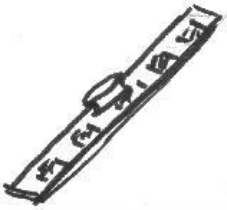	8
7	14	12	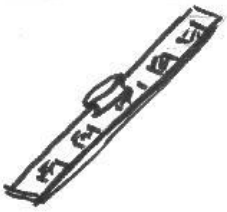

	3		12
7	13	15	
	9	17	18

	5	13	9
6		16	17
	8	11	

8	5	18	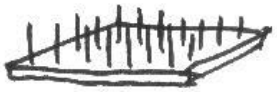
7	15	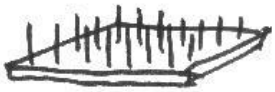	13
4	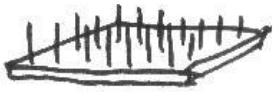	17	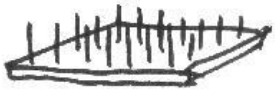

9	10	16	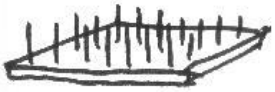
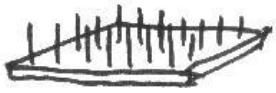	11	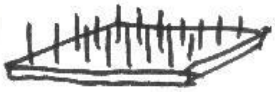	8
7	14	12	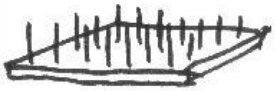

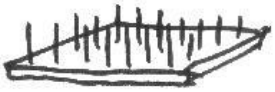	3	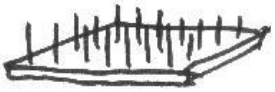	12
7	13	15	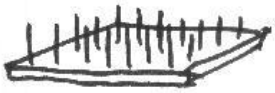
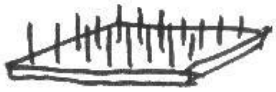	9	17	18

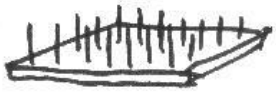	5	13	9
6	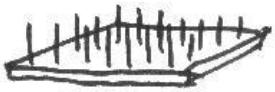	16	17
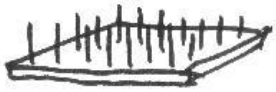	8	11	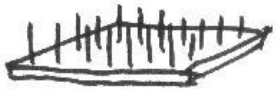

8	5	18	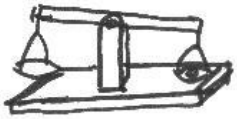
7	15	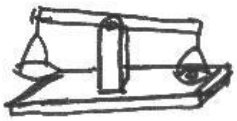	13
4	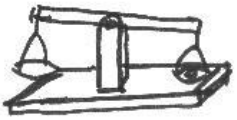	17	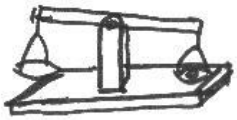

9	10	16	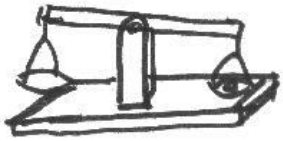
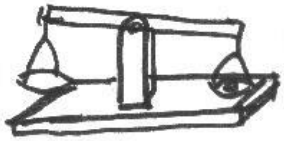	11	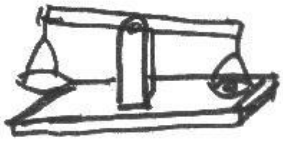	8
7	14	12	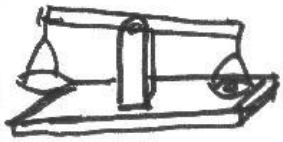

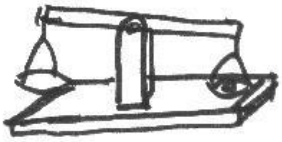	3	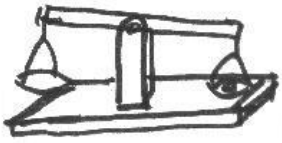	12
7	13	15	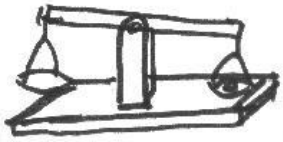
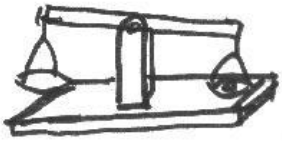	9	17	18

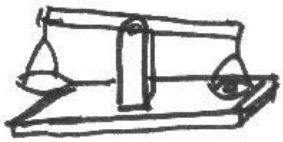	5	13	9
6	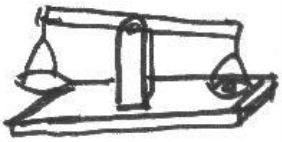	16	17
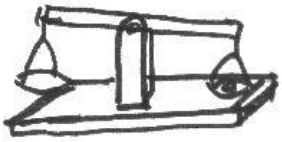	8	11	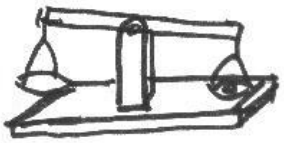

8	5	18	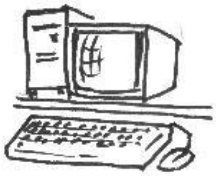
7	15	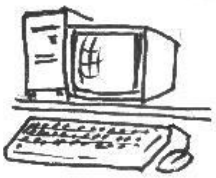	13
4	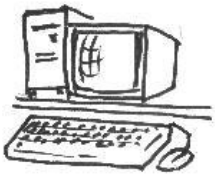	17	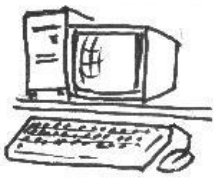

9	10	16	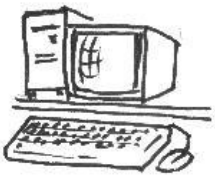
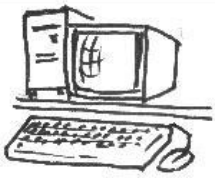	11	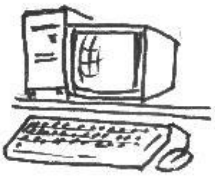	8
7	14	12	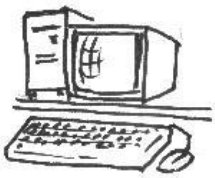

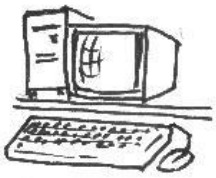	3	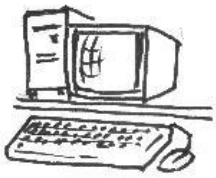	12
7	13	15	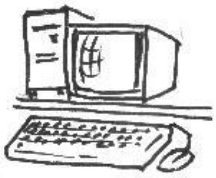
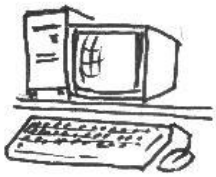	9	17	18

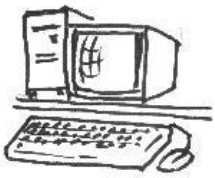	5	13	9
6	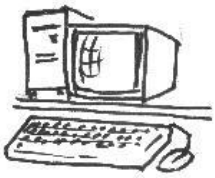	16	17
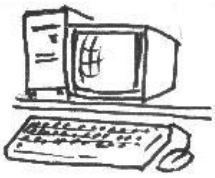	8	11	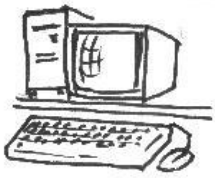